Cambridge Assessment International Education

Cambridge International AS & A Level

GEOGRAPHY **9696/01**

Paper 1 Core Physical Geography **For examination from 2020**

SPECIMEN INSERT **1 hour 30 minutes**

0123456789

INFORMATION

- This insert contains all the resources referred to in the questions.
- You may annotate this insert and use the blank spaces for planning. **Do not write your answers** on the insert.

This document has **4** pages. Blank pages are indicated.

© UCLES 2019

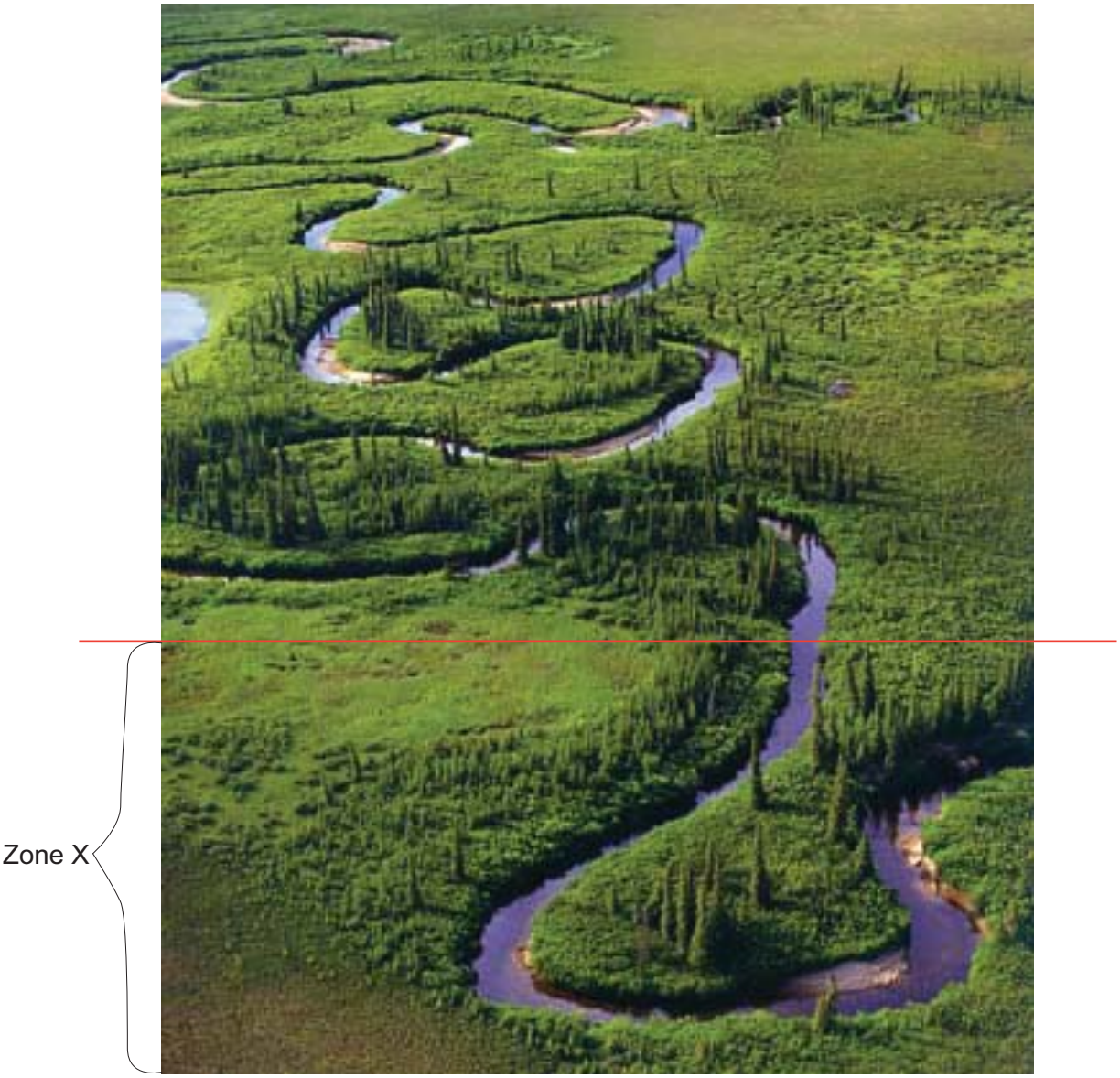

Fig. 1.1 for Question 1

A meandering river

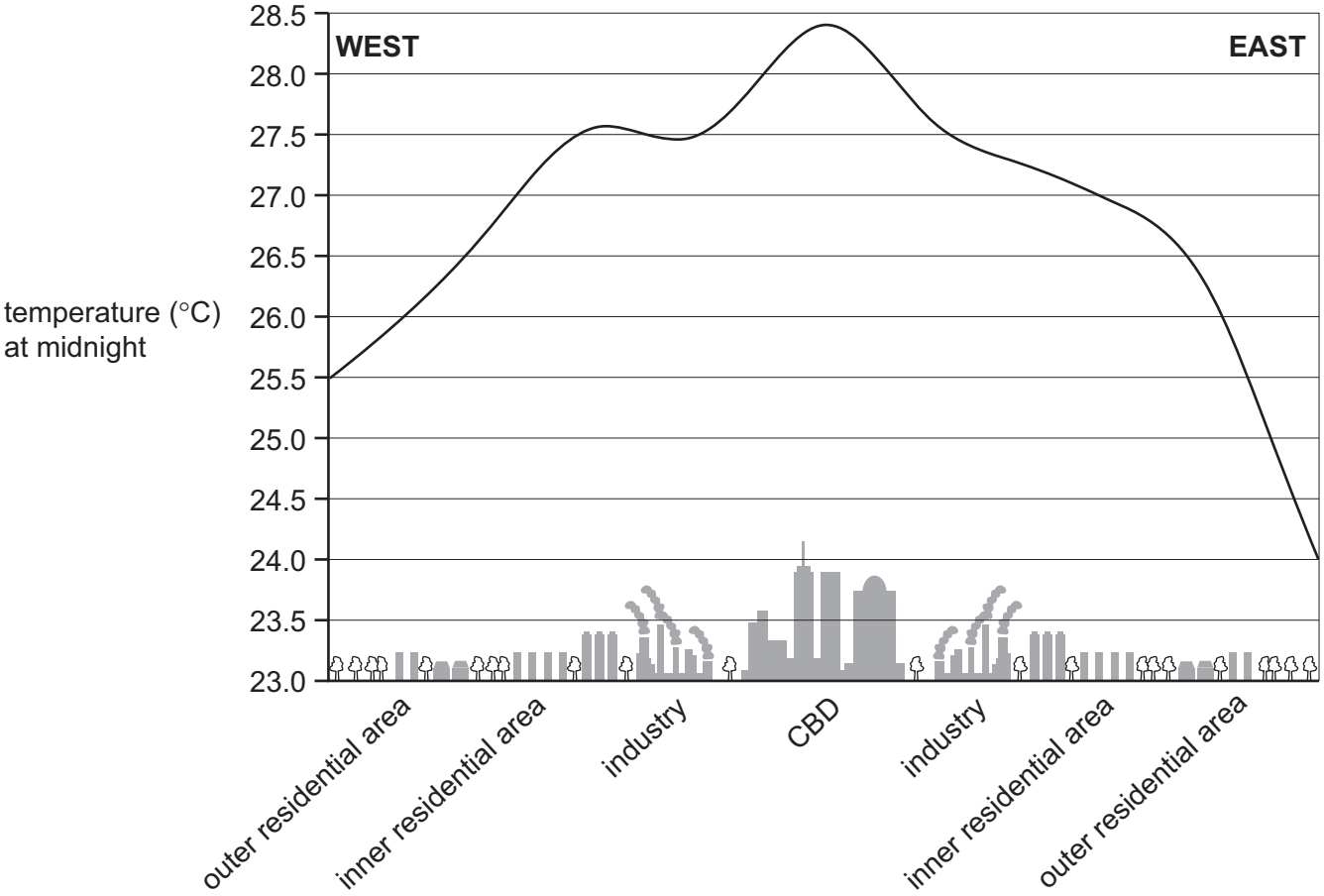

Fig. 2.1 for Question 2

Temperature at midnight across an urban area

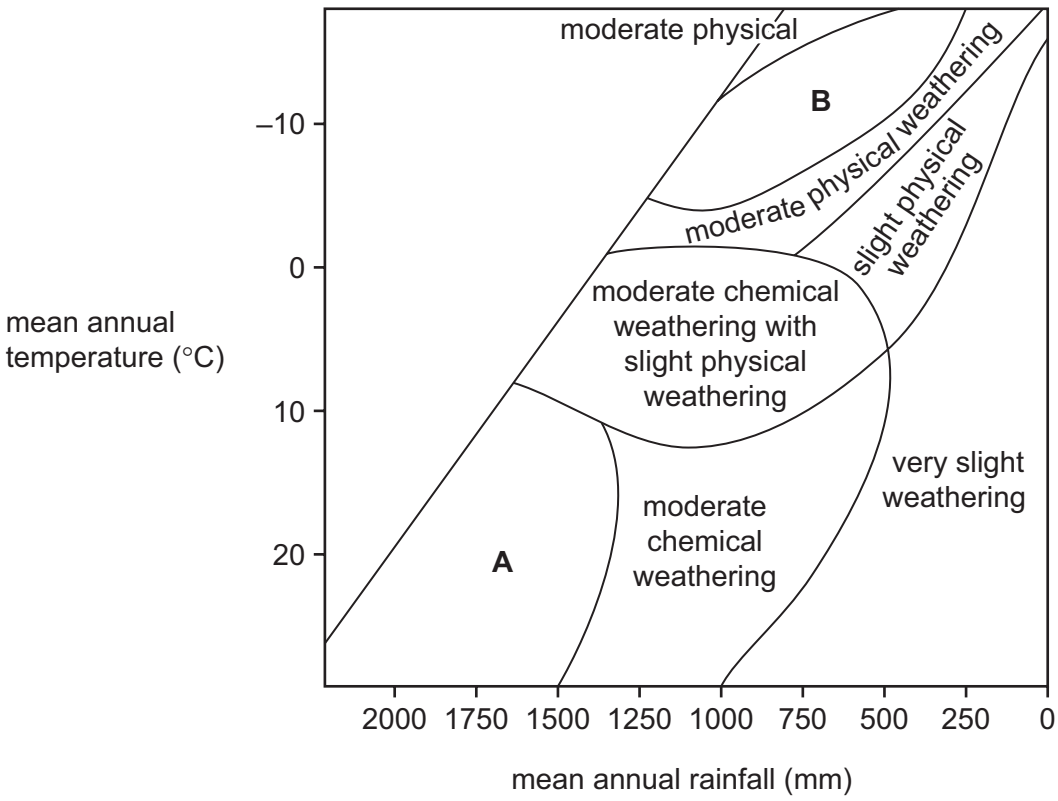

Fig. 3.1 for Question 3

Types of weathering, rainfall and temperature

Copyright Acknowledgements:

Question 1 © Andrew Stacey; http://www.stacey.peak-media.co.uk/year7/7-7Rivers/7j-7meanders/341.jpg.
Question 2 © http://www.sde.nus.edu.sg/common/images/research_highlightsB01b.jpg.

Permission to reproduce items where third-party owned material protected by copyright is included has been sought and cleared where possible. Every reasonable effort has been made by the publisher (UCLES) to trace copyright holders, but if any items requiring clearance have unwittingly been included, the publisher will be pleased to make amends at the earliest possible opportunity.

Cambridge Assessment International Education is part of the Cambridge Assessment Group. Cambridge Assessment is the brand name of the University of Cambridge Local Examinations Syndicate (UCLES), which itself is a department of the University of Cambridge.

© UCLES 2019